Which one would you choose?

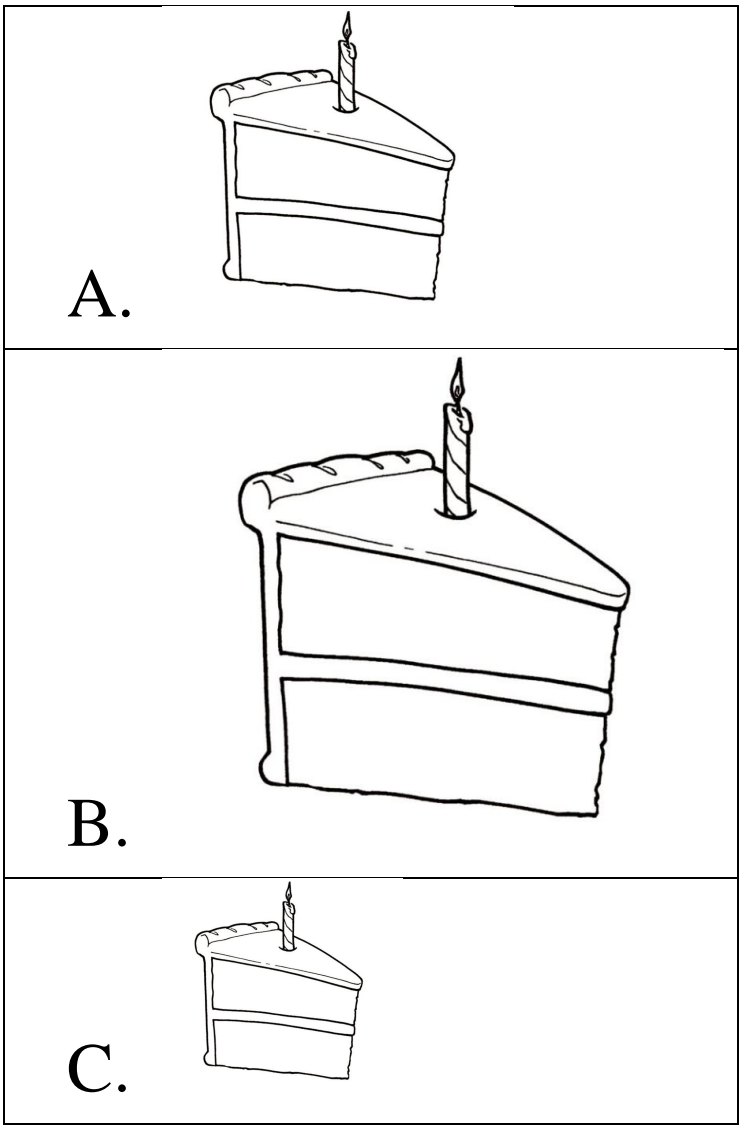

Which one is the biggest?
Which one is the smallest?